Written examination: 15. Dec. 2024

Course name and number: **02323 Introduction to Statistics**

Duration: 4 hours

Aids and facilities allowed: All, except access to Internet

The questions were answered by

_____ _____ _____

(student number) (signature) (table number)

This exam consists of 30 questions of the "multiple choice" type, which are divided between 13 exercises. To answer the questions, you need to fill in the "multiple choice" form on exam.dtu.dk.

5 points are given for a correct "multiple choice" answer, and −1 point is given for a wrong answer. ONLY the following 5 answer options are valid: 1, 2, 3, 4, or 5. If a question is left blank or an invalid answer is entered, 0 points are given for the question. Furthermore, if more than one answer option is selected for a single question, which is in fact technically possible in the online system, 0 points are given for the question. The number of points needed to obtain a specific mark or to pass the exam is ultimately determined during censoring.

The final answers should be given by filling in and submitting the form.
The table provided here is ONLY an emergency alternative.
Remember to provide your student number if you do hand in on paper.

Exercise	I.1	I.2	I.3	II.1	II.2	III.1	III.2	IV.1	IV.2	V.1
Question	(1)	(2)	(3)	(4)	(5)	(6)	(7)	(8)	(9)	(10)
Answer	3	2	2	2	2	4	2	4	5	5

Exercise	V.2	VI.1	VI.2	VI.3	VI.4	VI.5	VII.1	VII.2	VIII.1	IX.1
Question	(11)	(12)	(13)	(14)	(15)	(16)	(17)	(18)	(19)	(20)
Answer	5	4	4	3	2	5	3	3	1	1

Exercise	X.1	X.2	XI.1	XI.2	XII.1	XII.2	XII.3	XII.4	XII.5	XIII.1
Question	(21)	(22)	(23)	(24)	(25)	(26)	(27)	(28)	(29)	(30)
Answer	4	4	5	3	4	4	1	3	2	4

The exam paper contains 38 pages.

Continue on page 2

Using Python in this exam: *This version is the Python-version of the exam. A version using R is also available.*
Note that we use the following libraries and abbreviations in all Python code in this exam. We recommend that you copy paste this into your own script.

```
import numpy as np
import matplotlib.pyplot as plt
import pandas as pd
import scipy.stats as stats
import statsmodels.api as sm
import statsmodels.formula.api as smf
import statsmodels.stats.power as smp
import statsmodels.stats.proportion as smprop
```

Please be aware that certain characters ("~", "_", "^", etc.) may not transfer correctly if you choose to copy paste from the exam template. If you get error messages please check that all the special characters are correctly typed into your code (you may need to re-type manually).

Multiple choice questions: *Note that in each question, one and only one of the answer options is correct. Furthermore, not all the suggested answers are necessarily meaningful. Always remember to round your own result to the number of decimals given in the answer options before you choose your answer. Also remember that there may be slight discrepancies between the result of the book's formulas and corresponding built-in functions in Python.*

Exercise I

A sample is read into Python with:

```
x = np.array([-5.99, -0.98, -1.77, -4.79, 3.14, -4.28, -4.84, -1.54, -4.99,
     -0.44, -3.56, -1.47, -0.61, -7.45])
```

Question I.1 (1)

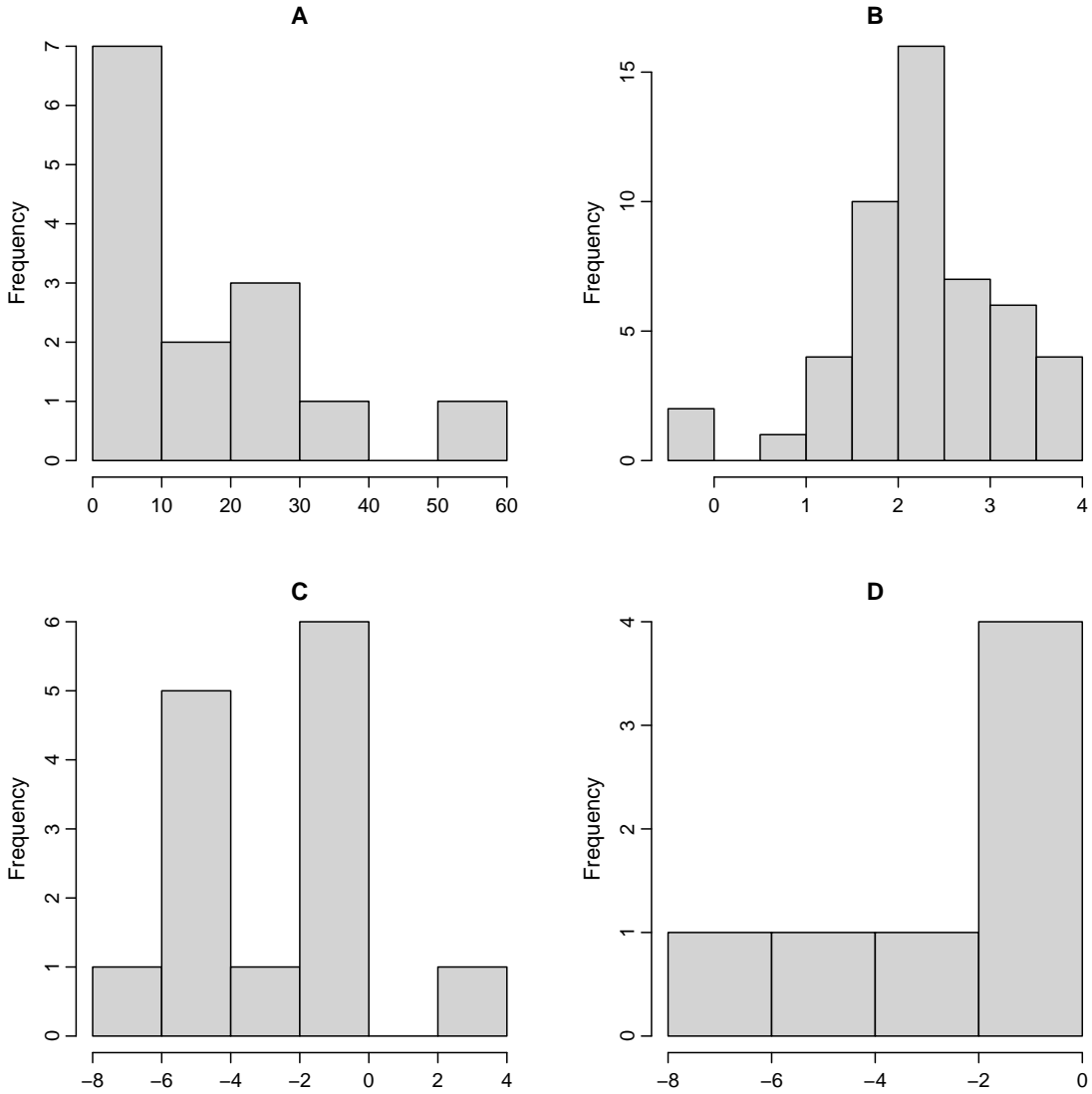

Which of the plots is a histogram of the sample?

1 ☐ Only Plot A.

2 ☐ Only Plot B.

3* ☐ Only Plot C.

4 ☐ Only Plot D.

5 ☐ Both C and D are both histograms of the sample (with different bin-size).

---------- FACIT-BEGIN ----------

The sample has mostly negative values ranging from -7.45 to -0.44 and only one positive value 3.14. Hence, only Plot C is a histogram of the sample.

---------- FACIT-END ----------

Question I.2 (2)

What is the sample standard deviation?

1 ☐ $s = 7.76$

2* ☐ $s = 2.79$

3 ☐ $s = 0.83$

4 ☐ $s = -1.83$

5 ☐ $s = 7.98$

---------- FACIT-BEGIN ----------

We read the data and calculate:

```
np.std(x, ddof=1)


2.7853148065216207
```

---------- FACIT-END ----------

Question I.3 (3)

Assuming that the observations in the sample are independent and identically normal distributed, what is the correct 99% confidence interval for the population mean?

1 ☐ $-2.8264 \pm 2.9768 \cdot \frac{7.758}{13}$

2* ☐ $-2.8264 \pm 3.0123 \cdot \frac{2.7853}{\sqrt{14}}$

3 ☐ $-2.8264 \pm 1.96 \cdot \frac{2.7853}{\sqrt{13}}$

4 ☐ $-2.8264 \pm 2.1604 \cdot \frac{2.7853}{\sqrt{14}}$

5 ☐ $-2.8264 \pm 1.96 \cdot \frac{7.758}{13}$

---------- FACIT-BEGIN ----------

See Method **??**, and find the formula

$$\bar{x} \pm t_{0.995} \cdot \frac{\sqrt{s^2}}{\sqrt{n}}$$

---------- FACIT-END ----------

Continue on page 6

Exercise II

In a pass/fail course, a class of $n = 30$ students was evaluated, with the results presented below. A score of 0 indicates 'failed' and a score of 1 indicates 'passed'.

1	0	1	1	1	0	1	1	1	1
0	0	0	0	1	1	0	1	1	1
1	1	1	1	1	1	0	0	1	1

The data can be read into Python using the code chunk:

```
data = np.array([1,0,1,0,0,1,1,0,1,1,0,1,1,1,1,0,1,1,1,0,0,1,1,0,1,1,1,1,1,1])
```

Question II.1 (4)

What is the estimated probability of passing the course and its 95% confidence interval, assuming the usual assumptions are satisfied (Note: The result is based on the equation given in the textbook, but confidence intervals calculated using in-built functions in Python, may give slightly different results).

1 ☐ $\hat{p} = 0.70$ and $[0.49, 0.91]$

2* ☐ $\hat{p} = 0.70$ and $[0.54, 0.86]$

3 ☐ $\hat{p} = 0.76$ and $[0.57, 0.95]$

4 ☐ $\hat{p} = 0.70$ and $[0.61, 0.79]$

5 ☐ $\hat{p} = 0.76$ and $[0.51, 0.89]$

---------- FACIT-BEGIN ----------

Since in the sample $x = 21$ of $n = 285$, we use can use the formula

```
x = 21

n = 30

phat = x/n

print(phat - stats.norm.ppf(0.975, 0, 1) * np.sqrt(phat*(1-phat)/n))
```

```
0.5360176480688885
```

```python
print(phat + stats.norm.ppf(0.975, 0, 1) * np.sqrt(phat*(1-phat)/n))
```

```
0.8639823519311114
```

---------- FACIT-END ----------

Question II.2 (5)

What is the standard error of $\hat{p}$ if the "Plus 2" approach is used in the calculation of the confidence interval?

1 ☐ $\hat{\sigma}_{\hat{p}} = 0.0786$

2* ☐ $\hat{\sigma}_{\hat{p}} = 0.0802$

3 ☐ $\hat{\sigma}_{\hat{p}} = 0.0868$

4 ☐ $\hat{\sigma}_{\hat{p}} = 0.0883$

5 ☐ $\hat{\sigma}_{\hat{p}} = 0.0918$

---------- FACIT-BEGIN ----------

```python
phat2 = (x+2)/(n+4)

print(np.sqrt(phat2*(1-phat2)/(n+4)))
```

```
0.08023094083513455
```

---------- FACIT-END ----------

Continue on page 8

Exercise III

In a study examining the difference in taste between regular and decaffeinated coffee, a taster has 4 cups containing coffee. Each cup contains either regular or decaffeinated coffee. The taster knows that there are two cups of each. The taster chose two cups at random.

Question III.1 (6)

What is the probability that the taster selected regular coffee in one of the cups and decaffeinated coffee in the other one (not taking into account the order of which they were chosen)?

1 ☐ 1/4

2 ☐ 1/3

3 ☐ 1/2

4* ☐ 2/3

5 ☐ 3/4

---------- FACIT-BEGIN ----------

The experiment is a case of drawing without replacement and therefore follows the hypergeometric distribution.

```
# Parameters

M = 2 + 2  # total population size (m + n)

n = 2  # number of successes in the population (m)

N = 2  # number of draws (k)

x = 1  # number of observed successes

# Calculate the probability mass function

print(stats.hypergeom.pmf(x, M, n, N))


0.6666666666666666
```

```
# Directly, the probability of getting two cups of regular coffee

(1/2*1/3)


0.16666666666666666


# the probability of getting two cups of decaffeinated coffee

(1/2*1/3)


0.16666666666666666


# Hence not getting either is

1 - 2 * (1/2*1/3)


0.6666666666666667


# Or finally, just say that the first cup drawn doesn't matter

# and the in the second draw there is 2 out of 3 that fulfills the expression.
```

---------- FACIT-END ----------

Question III.2 (7)

In another study examining the ability to detect the difference between regular and decaffeinated coffee, 30 participants are given a cup of each type to taste. Past studies suggest a 85% probability ($p = 0.85$) that individuals can detect the difference between regular and decaffeinated. Let Y represent the number of participants out of 30 who can differentiate between the two types. What is the variance of Y?

1 ☐ $\mathrm{V}(Y) = 5.37$

2* ☐ $\mathrm{V}(Y) = 3.83$

3 ☐ $\mathrm{V}(Y) = 3.11$

4 ☐ $\mathrm{V}(Y) = 2.79$

5 ☐ $\mathrm{V}(Y) = 1.10$

---------- FACIT-BEGIN ----------

In this setup it is "drawing" with replacement, hence X follows a binomial distribution

$$X \sim B(n = 30, p = 0.85)$$

and we can use Theorem **??** to find the variance

```
n = 30

p = 0.85

result = n * p * (1 - p)

print(result)


3.8250000000000006
```

---------- FACIT-END ----------

Continue on page 11

Exercise IV

The lifetime of a certain type of battery, measured in years, follows an exponential distribution with a mean of 50 years.

Question IV.1 (8)

What is the probability that a battery will last less than 25 years?

1 ☐ $e^{-\frac{25}{50}}$

2 ☐ $1 - e^{-\frac{50}{25}}$

3 ☐ $e^{-\frac{50}{25}}$

4* ☐ $1 - e^{-\frac{25}{50}}$

5 ☐ $e^{-\frac{25}{50}} - e^{-\frac{50}{25}}$

---------- FACIT-BEGIN ----------

To solve this problem, we'll use the exponential distribution formula with $\lambda = \frac{1}{\mu} = \frac{1}{50}$ and $x = 25$

$P(X \leq x) = 1 - e^{-\lambda x}$

---------- FACIT-END ----------

Question IV.

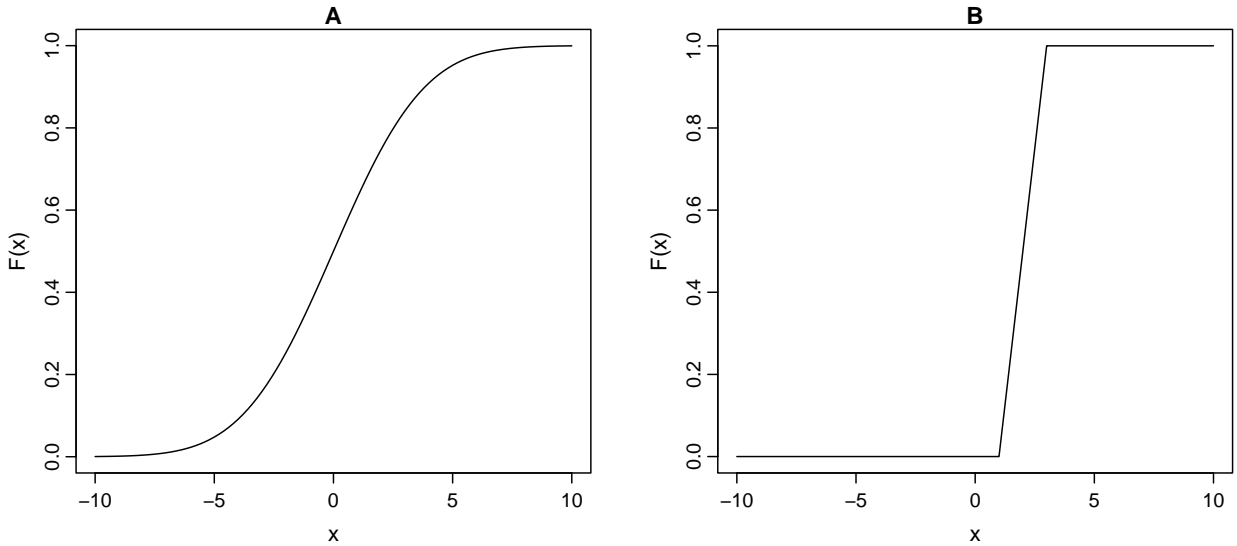

2 (9)

Below are two plots: one is a normal distribution CDF and the other is a uniform distribution CDF.

One of the statements is correct, judging from the plots, which one is that?

1 ☐ Plot A is a uniform distribution CDF with $a = 3$ and $b = 1$. Plot B is a normal distribution CDF with $\mu = -5$ and $\sigma = 10$.

2 ☐ Plot A is a uniform distribution CDF with $\mu = -5$ and $\sigma = 10$. Plot B is a normal distribution CDF with $a = 3$ and $b = 1$.

3 ☐ Plot A is a normal distribution CDF with $\mu = -5$ and $\sigma = 10$. Plot B is a uniform distribution CDF with $a = 3$ and $b = 1$.

4 ☐ Plot A is a normal distribution CDF with $\mu = 7$ and $\sigma = 1$. Plot B is a uniform distribution CDF with $a = -5$ and $b = 5$.

5* ☐ Plot A is a normal distribution CDF with $\mu = 0$ and $\sigma = 3$. Plot B is a uniform distribution CDF with $a = 1$ and $b = 3$.

---------- FACIT-BEGIN ----------

Plot A is clearly the normal CDF, since it's smooth. Plot B reveals that $a = 1$ and $b = 3$, since that's the two points of the uniform CDF where a change in the slope occurs.

---------- FACIT-END ----------

Continue on page 13

Exercise V

In an agricultural study, researchers are investigating the effectiveness of two different fertilizers, A and B, on increasing crop yield. They randomly select 20 plots of land and apply Fertilizer A to 10 plots and Fertilizer B to the remaining 10 plots. After the harvest, they record the yield (in units "bushels per acre" $= 6.73g/m^2$) from each plot. The researchers want to determine if there is a significant difference in the mean yield between the two fertilizers.

Yield data is recorded as follows:

$\text{Fertilizer}_A : 45, 48, 50, 42, 47, 49, 43, 44, 46, 41$
$\text{Fertilizer}_B : 51, 53, 52, 50, 55, 48, 54, 49, 56, 52$

All the measurements are assumed to be independent and the yield populations follow normal distributions.

Question V.1 (10)

What is the test statistic and 99% confidence interval for the difference in mean crop yield between fertilizers (fertilizer A minus fertilizer B) (both results must be correct)?

1 ☐ -5.17, [-8.39, -4.61]

2 ☐ -4.17, [-8.68, -4.32]

3 ☐ -5.76, [-9.14, -3.85]

4 ☐ -5.17, [-9.15, -3.85]

5*☐ -5.17, [-10.13, -2.87]

---------- FACIT-BEGIN ----------

Read fertilizer yield data

```
fertilizerA = [45, 48, 50, 42, 47, 49, 43, 44, 46, 41]

fertilizerB = [51, 53, 52, 50, 55, 48, 54, 49, 56, 52]
```

Perform two-sample t-test

```
result = stats.ttest_ind(fertilizerA, fertilizerB, equal_var=False)

print(result.statistic)


-5.16567619255367


print(result.confidence_interval(0.99))


ConfidenceInterval(low=-10.132475521386743, high=-2.8675244786132565)
```

---------- FACIT-END ----------

Question V.2 (11)

Denoting the mean yield for fertilizer A as μ_{A} and the mean yield for fertilizer B as μ_{B}, what should be the conclusion for the following null hypothesis

$$H_0 : \mu_{\mathrm{A}} - \mu_{\mathrm{B}} = 0$$

on significance level $\alpha = 0.05$ (both conclusion and argument must be correct)?

1 ☐ The null hypothesis is accepted, since the p-value is 0.23.

2 ☐ The null hypothesis is rejected, since the p-value is 0.0023.

3 ☐ The null hypothesis is rejected, since the 95% confidence interval contains zero.

4 ☐ The null hypothesis is rejected, since the 99% confidence interval contains zero.

5* ☐ The null hypothesis is rejected, since the 95% confidence interval does not contain zero.

---------- FACIT-BEGIN ----------

The arguments of the first four are incorrect based on the theories for rejection rules and therefore the correct answer is "The null hypothesis is rejected, since the 95% confidence interval does not contain zero."

---------- FACIT-END ----------

Continue on page 15

Exercise VI

A toy shop sells marbles made of glass. The marbles are approximately the same size with mean diameter (D) 1 cm, but the variance is only stated in terms of weight (W): $\sigma_W^2 = 0.03^2$. The marble weights follow a normal distribution.

The expression relating weight to diameter is

$$W = \rho \cdot \frac{4}{3} \cdot \pi \cdot \left(\frac{D}{2}\right)^3$$

and therefore the expression relating diameter to weight is

$$D = 2\left(\frac{3W}{4\pi\rho}\right)^{1/3}$$

Where $\rho = 2.6$ g/cm^3 is the density (equal to the density of glass). You can use $\pi = 3.14$, and $\mu_W = W(\mu_D)$.

Question VI.1 (12)

A customer wants to know the standard deviation of the diameter of the marbles (σ_D). Luckily, the customer has studied error propagation and knows how to approximate σ_D from σ_W. What is the standard deviation of the diameters of the marbles?

1 ☐ $\sigma_D = 0.006$ cm

2 ☐ $\sigma_D = 0.086$ cm

3 ☐ $\sigma_D = 0.015$ cm

4* ☐ $\sigma_D = 0.007$ cm

5 ☐ $\sigma_D = 0.04$ cm

---------- FACIT-BEGIN ----------

σ_d can be calculated either using error propagation or by simulation.

```
mean_weight = 2.6 * 4/3 * np.pi * (1/2)**3

deriv       = 2 * 1/3 * ( (3*mean_weight)/(4*np.pi*2.6) )**(-2/3) * 3/(4*np.pi*2.6)

print(np.sqrt(deriv**2 * 0.03**2))
```

```
0.007345612758087475

# alternatively simulate

marbles_weight = stats.norm.rvs(size=1000000, loc=mean_weight, scale = 0.03)

marbles_vol = marbles_weight/2.6

marbles_dia = 2* (3*(marbles_vol)/(4*np.pi))**(1/3)

print(marbles_dia.std(ddof=1))

0.007342885691765893
```

---------- FACIT-END ----------

Question VI.

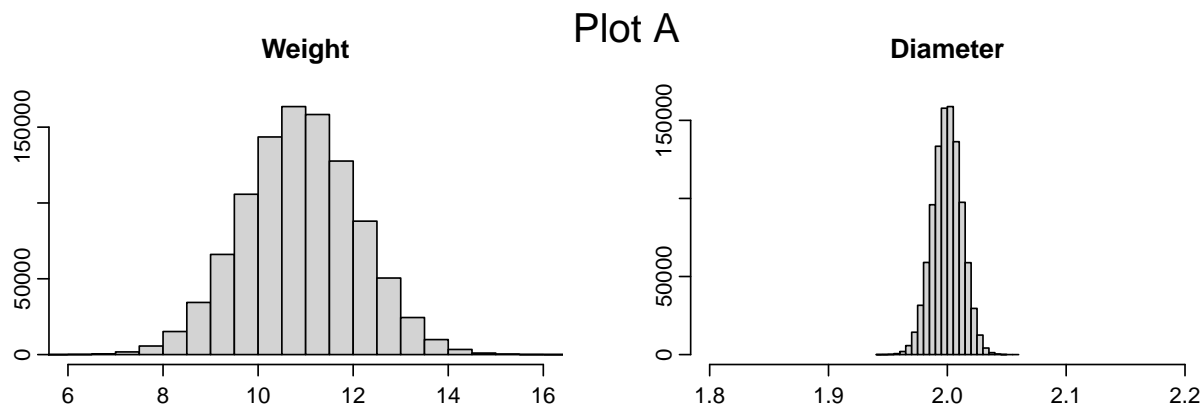

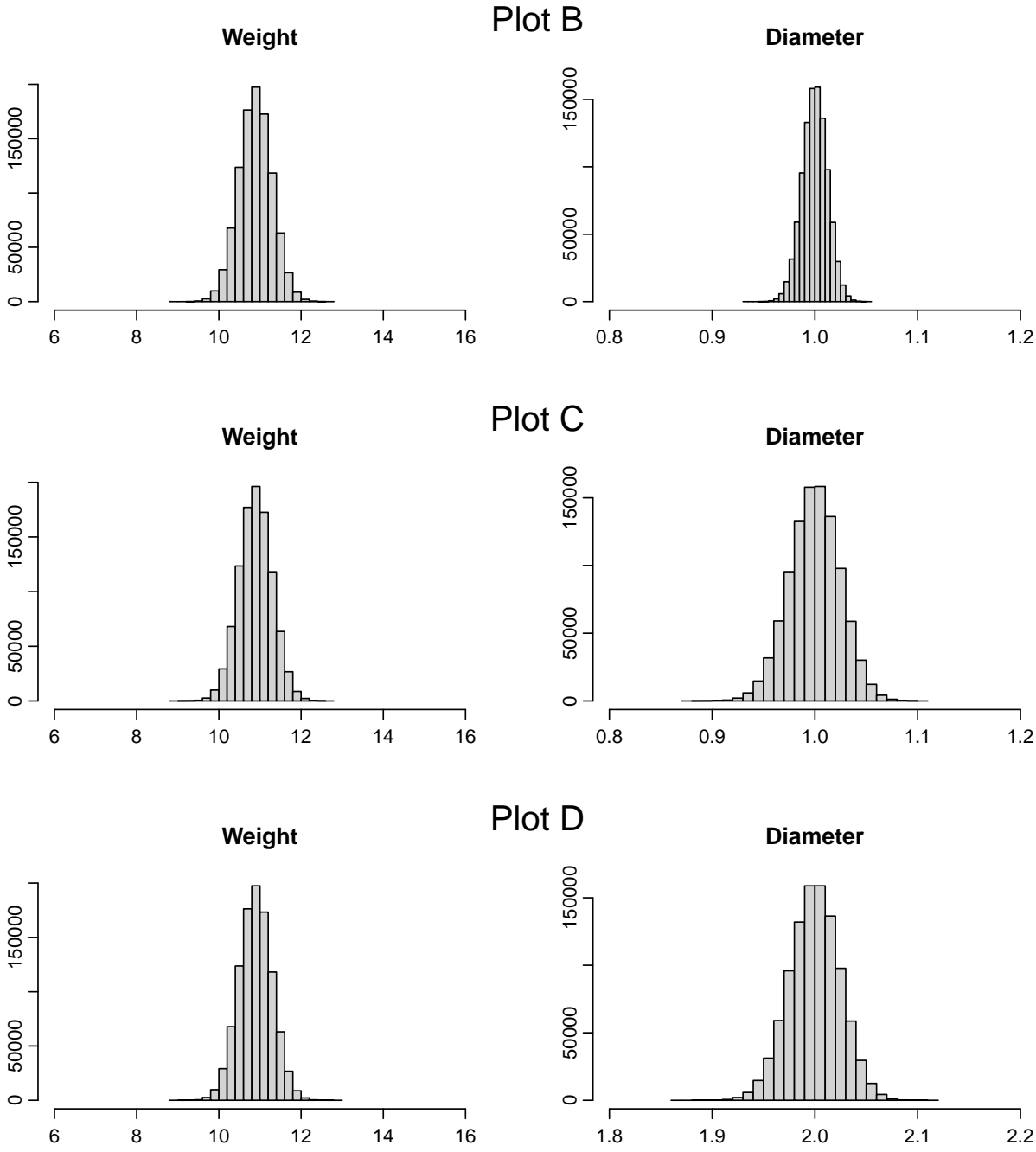

2 (13)

Another brand of marbles has mean diameter of 2 cm, $\sigma_W^2 = 0.4^2$ and density $\rho = 2.6$ g/cm^3. The weight of each marble may be calculated as $W = \rho \cdot \frac{4}{3} \cdot \pi \cdot \left(\frac{D}{2}\right)^3$. Which set of histograms matches the marbles from this other brand?

Plot B
Weight
Diameter
Plot C
Weight
Diameter
Plot D
Weight
Diameter
0
50000
150000
6
8
10
12
14
16
0.8
0.9
1.0
1.1
1.2
1.8
1.9
2.0
2.1
2.2

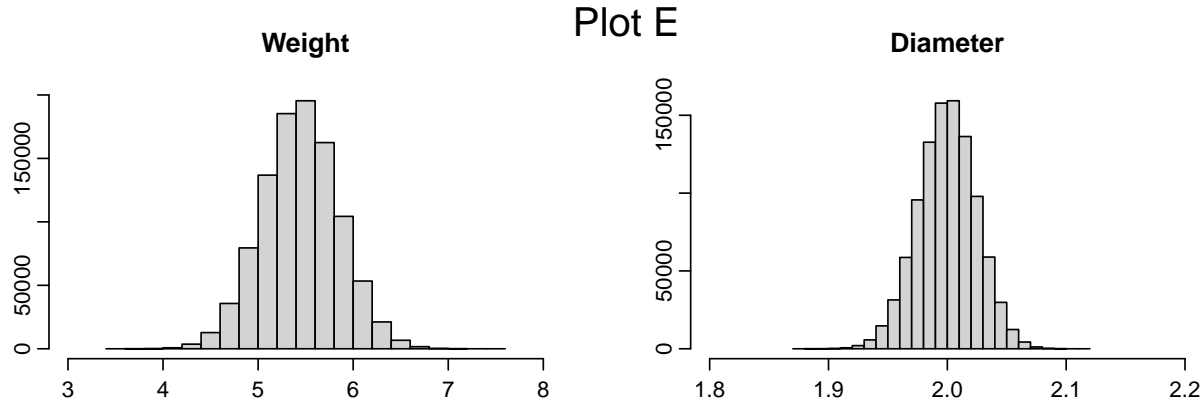

1 ☐ Plot A

2 ☐ Plot B

3 ☐ Plot C

4*☐ Plot D

5 ☐ Plot E

---------- FACIT-BEGIN ----------

The marbles with mean diameter of 2 cm, will have a mean weight of 11 g. So the distribution of weights should be centered around 11 and have a width corresponding to sd = 0.4. This is only true for plot B, C and D. The distribution of diameters should be centered around 2 cm - this leaves only plot D as an appropriate answer. We could also check the width of the distribution of diameters - this is easily done by simulation, which gives sd = 0.025 (corresponding to the width seen in plot D).

---------- FACIT-END ----------

Question VI.3 (14)

The toy shop gets new marbles delivered every month. Sometimes they find that some of the marbles are broken. The owner of the toy shop decides to take note of the deliveries that contain broken marbles. The time (measured in months) between deliveries containing broken marbles is stored in the variable x.

```
x = np.array([13, 4, 1, 17, 11, 2, 24, 25, 8, 4, 7, 7, 5, 6, 2, 13, 16, 3, 9, 11])
```

Use the book´s definition of sample quantiles to determine the IQR (*"Inter Quartile Range"*).

1 ☐ IQR = 4

2 ☐ IQR = 7.5

3* ☐ IQR = 9

4 ☐ IQR = 11

5 ☐ IQR = 12

---------- FACIT-BEGIN ----------

The IQR is the difference between the 0.25 and 0.75 sample quantiles, here computed using Definition **??**:

```
Q3 = np.percentile(x, [75], method='averaged_inverted_cdf')

Q1 = np.percentile(x, [25], method='averaged_inverted_cdf')

print(Q3-Q1)


[9.]
```

---------- FACIT-END ----------

Question VI.4 (15)

The owner of the toy shop decides that they will stop buying marbles from the given vendor if the incidents of deliveries with broken marbles becomes too frequent. Without assuming any distribution of time between deliveries with broken marbles, the owner of the toy shop makes a non-parametric 95% bootstrap confidence interval for the median time between such events. Which of the following Python codes calculates this confidence interval for the median correctly?

1 ☐
```
simsamples = np.random.choice(x, size=(10000, len(x)))
medians = np.median(simsamples, axis=1)
quantiles = np.quantile(medians, [0.05, 0.95], method="averaged_inverted_cdf")
print(quantiles)
```

2* ☐
```
simsamples = np.random.choice(x, size=(10000, len(x)))
medians = np.median(simsamples, axis=1)
quantiles = np.quantile(medians, [0.025, 0.975], method="averaged_inverted_cdf")
print(quantiles)
```

3 ☐
```
simsamples = stats.expon.rvs(size=(10000, len(x)), scale=np.mean(x))
medians = np.median(simsamples, axis=1)
quantiles = np.quantile(medians, [0.05, 0.95], method="averaged_inverted_cdf")
print(quantiles)
```

4 ☐
```
simsamples = stats.expon.rvs(size=(10000, len(x)), scale=np.mean(x))
medians = np.median(simsamples, axis=1)
quantiles = np.quantile(medians, [0.025, 0.975], method="averaged_inverted_cdf")
print(quantiles)
```

5 ☐
```
simsamples = np.random.choice(x, size=(10000, len(x)))
medians = np.median(simsamples, axis=1)
quantiles = np.quantile(medians, [0.005, 0.995], method="averaged_inverted_cdf")
print(quantiles)
```

---------- FACIT-BEGIN ----------

In order to obtain the desired interval, a large number of medians must be simulated. Subsequently, the endpoints of the confidence interval are chosen as the 0.025 and 0.975 sample quantiles of the simulated medians.

---------- FACIT-END ----------

Question VI.5 (16)

After some time the vendor makes an effort to increase the quality of the marbles by manually removing bags with broken marbles. Again the owner of the toy shop decides to take note of the deliveries that contain broken marbles. The time (measured in months) between deliveries containing broken marbles is stored in the variable y.

```
y = np.array([3,2,1,14,23,38,25,4,14,28,6,34,5,25,17,20,11,19,4,9])
```

Hereafter the following calculations are made in order to test whether the new effort to increase quality has made any difference:

```
simXsamples = stats.expon.rvs(size=(10000, len(x)), scale=np.mean(x))

simYsamples = stats.expon.rvs(size=(10000, len(y)), scale=np.mean(y))

simDiff = np.median(simXsamples, axis=1) - np.median(simYsamples, axis=1)
```

```
print(np.percentile(simDiff, [0.5, 99.5], method="averaged_inverted_cdf"))
```

```
[-15.8691798    5.10555541]
```

```
print(np.percentile(simDiff, [2.5, 97.5], method="averaged_inverted_cdf"))
```

```
[-12.40129205   3.13755755]
```

```
print(np.percentile(simDiff, [5, 95], method="averaged_inverted_cdf"))
```

```
[-10.80677812   1.87399112]
```

Which of the following statements is correct?

1 ☐ The analysis makes no assumptions about the distributions of x and y. At $\alpha = 1\%$ significance level it may be concluded that there is no significant difference in medians.

2 ☐ The analysis assumes that both x and y are normally distributed. At $\alpha = 5\%$ significance level it may be concluded that there is no significant difference in medians.

3 ☐ The analysis assumes that both x and y are exponentially distributed. At $\alpha = 1\%$ significance level it may be concluded that there is a significant difference in medians.

4 ☐ The analysis makes no assumptions about the distributions of x and y. At $\alpha = 5\%$ significance level it may be concluded that there is a significant difference in medians.

5* ☐ None of the statements above are correct.

---------- FACIT-BEGIN ----------

The simulations assume that the observations in both samples are exponentially distributed. As the 95% parametric bootstrap confidence interval for the difference between the medians contains 0, no significant difference is established. There is no answer stating that!

---------- FACIT-END ----------

Continue on page 22

Exercise VII

Suppose we have collected exam scores from two groups:

Group 1: 82, 91, 85, 89, 88

Group 2: 76, 84, 80, 82, 83

We assume that the exam scores follow normal distributions with equal variances. Additionally, we assume that the exam scores can be considered independent and identically distributed (i.i.d.), within each group.

Question VII.1 (17)

What is the estimate of the pooled variance?

1 ☐ 9.00

2 ☐ 27.10

3* ☐ 11.25

4 ☐ 10.00

5 ☐ 8.00

---------- FACIT-BEGIN ----------

Apply Method 3.52

```
g1 = np.array([82, 91, 85, 89, 88])

g2 = np.array([76, 84, 80, 82, 83])


s1 = np.std(g1, ddof=1)  # Sample standard deviation

s2 = np.std(g2, ddof=1)  # Sample standard deviation

n1 = len(g1)

n2 = len(g2)
```

```
sp2 = (((n1 - 1) * s1**2) + ((n2 - 1) * s2**2)) / (n1 + n2 - 2)

print(sp2)


11.250000000000002
```

---------- FACIT-END ----------

Question VII.2 (18)

What is the minimum number of observations required in each group (same number of observations in both groups) to achieve a power of 99% for detecting a difference in means of at least 4 between the two groups, assuming the variance is 20 (equal variances in both groups) and a significance level of 1%?

1 ☐ At least 56 (or 55, depending on calculation method)

2 ☐ At least 39 (or 38, depending on calculation method)

3* ☐ At least 62 (or 61, depending on calculation method)

4 ☐ At least 32 (or 31, depending on calculation method)

5 ☐ At least 82 (or 79, depending on calculation method)

---------- FACIT-BEGIN ----------

```
delta = 4

sd = np.sqrt(20)

alpha = 0.01

power = 0.99



smp.TTestIndPower().solve_power(effect_size=delta/sd, alpha=alpha,

power=power, ratio=1.0)
```

```
61.76603735248079

(1+1)*(sd/delta*(stats.norm.ppf(power)+stats.norm.ppf(1-alpha/2)))**2

60.07835270120431
```

and round up.

---------- FACIT-END ----------

Continue on page 25

Exercise VIII

In preparation for a conference, organizers need to plan coffee breaks efficiently. They estimate that the number of attendees needing coffee will follow a Poisson distribution and that, on average, 200 attendees will need coffee every hour. The organizers set up enough coffee stations to serve 240 attendees per hour.

Question VIII.1 (19)

What is the probability that, during a randomly selected hour, the number of attendees needing coffee exceeds the capacity?

1* ☐ 0.0027

2 ☐ 0.023

3 ☐ 0.11

4 ☐ 0.24

5 ☐ 0.0045

---------- FACIT-BEGIN ----------

Let X represent the number of guests arriving at the coffee stations in a randomly selected hour, then $X \sim Pois(200)$. The capacity is 240 per hour, hence we need to calculate $P(X > 240) = 1 - P(X \leq 240)$:

```
1 - stats.poisson.cdf(240, mu=200)


0.002668972916891499
```

---------- FACIT-END ----------

Continue on page 26

Exercise IX

In a certain production company, the productivity of its employees follows a normal distribution. Monthly, 50% of the employees can make 170 units or more (and thus 50% can produce under 170 units). Suppose that 68.3% of the employees of the company produce within the interval 160-180 units (and thus 84.1% produce below 180 units).

Question IX.1 (20)

What percentage of employees produce at least 190 units?

1* ☐ $\approx 2.275\%$

2 ☐ $\approx 1.1\%$

3 ☐ $\approx 4.3\%$

4 ☐ $\approx 0.52\%$

5 ☐ $\approx 0.09\%$

---------- FACIT-BEGIN ----------

First we can see that since the median equals the mean, the mean is 170 units

Then we determine the standard deviation, based on the concept that 68.3% of the data fall withing one standard deviation from the mean, i.e. 160-180, which are 10 units from the mean 170. So, `sd` = 10.

```
result = 1 - stats.norm.cdf(190, loc=170, scale=10)

print(result)


0.02275013194817921
```

---------- FACIT-END ----------

Continue on page 27

Exercise X

A technology company has recorded its monthly sales figures over a period of three years (36 months). The monthly sales numbers are summarized in the below table showing the average monthly sales and the sample standard deviation of the monthly sales for each of the three years.

Year	2021	2022	2023
Average monthly sales (M DKK)	391.2	402.5	429.4
Standard deviation of monthly sales (M DKK)	22.3	27.5	26.7

The engineers at the company then formulates a one-way ANOVA model for the data using the monthly sales as the response variable and the year as *the treatment*.

Question X.1 (21)

In the ANOVA model, what is the residual mean square (MSE)?

1 ☐ 25.50

2 ☐ 162.56

3 ☐ 407.70

4* ☐ 655.48

5 ☐ 1966.43

---------- FACIT-BEGIN ----------

The engineers apply Theorem 8.4 to calculate the residual mean square. In this question, there are $n = 36$ observations (months) equally divided into $k = 3$ groups (years), and Equation (8-14) thus becomes:

$$\text{MSE} = \frac{(n_1 - 1)s_1^2 + (n_2 - 1)s_2^2 + (n_3 - 1)s_3^2}{n - k} = \frac{11 \cdot 22.3^2 + 11 \cdot 27.5^2 + 11 \cdot 26.7^2}{36 - 3} = 655.48.$$

These calculations are performed with the code:

```
MSE = (11*22.3**2+11*27.5**2+11*26.7**2)/(36-3)

print(MSE)


655.4766666666667
```

---------- FACIT-END ----------

Question X.2 (22)

The engineers pre-planned to calculate pairwise confidence intervals for $\mu_{2022} - \mu_{2021}$ and $\mu_{2023} - \mu_{2022}$ using an overall significance level of 10%, where μ_i refers to the mean monthly sales for year i. Which quantile from the t-distribution must be used in the calculations of the confidence intervals?

1 ☐ The 90% quantile of the t-distribution with 33 degrees of freedom

2 ☐ The 95% quantile of the t-distribution with 33 degrees of freedom

3 ☐ The 95% quantile of the t-distribution with 34 degrees of freedom

4* ☐ The 97.5% quantile of the t-distribution with 33 degrees of freedom

5 ☐ The 97.5% quantile of the t-distribution with 34 degrees of freedom

---------- FACIT-BEGIN ----------

The engineers use Method 8.9 to calculate the pairwise confidence intervals. Since two confidence intervals are calculated, the Bonferroni corrected significance level is given as

$$\alpha_{\text{Bonferroni}} = \alpha/M = 0.10/2 = 0.05,$$

where M refers to the number of confidence intervals. Therefore, the engineers must use the $1 - \alpha_{\text{Bonferroni}}/2 = 0.975$ quantile of the t-distribution with $n - k = 36 - 3 = 33$ degrees of freedom.

OBS: For the exam held in December 2024 we decided to accept both answer 2 and 4 ask correct answers for this question. The reason for this being that one would not always do a Bonferoni correction for only two tests and so the decision to do this here is a little specific to this course and the fact that we only include Bonferoni corrections in the chapter about ANOVA.

---------- FACIT-END ----------

Continue on page 29

Exercise XI

To study crime in Denmark, researchers are interested in the number of individuals placed in pretrial detention after their arrest. These figures are recorded and available through Statistics Denmark. The annual counts from 2015 to 2022 are categorized into three age groups: "Young" (ages 15-29), "Mid-age" (ages 30-39), and "Old" (ages 40 and above). The data is read into Python using the following code:

```
tbl = np.array([[2048, 1072, 821],
                [2208, 998, 836],
                [2359, 1092, 853],
                [2138, 1093, 880],
                [1984, 935, 799],
                [1777, 872, 860],
                [1604, 818, 729],
                [1564, 943, 753]])
tbl = pd.DataFrame(tbl,
                   index=['2015','2016','2017','2018',
                          '2019','2020','2021','2022'],
                   columns=['Young','Midage','Old'])
```

Question XI.1 (23)

Consider the null hypothesis that the age distribution of individuals placed in pretrial detention does not change over the years. What is the result and conclusion of the appropriate test (both argument and conclusion must be correct)?

1 ☐ The p-value is 0.24 and the conclusion is that there is no significant change in distribution across the years.

2 ☐ The p-value is $0.24 \cdot 10^{-10}$ and the conclusion is that there is a significant change in distribution in every year across all years.

3 ☐ The p-value is $0.24 \cdot 10^{-10}$ and the conclusion is that there is a significant change in distribution at least in one of the years.

4 ☐ The p-value is $4.1 \cdot 10^{-10}$ and the conclusion is that there is a significant change in distribution in every year across all years.

5* ☐ The p-value is $4.1 \cdot 10^{-10}$ and the conclusion is that there is a significant change in distribution at least in one of the years.

---------- FACIT-BEGIN ----------

```
chi2, p_val, dof, expected = stats.chi2_contingency(tbl, correction=False)

print(p_val)


4.10013664044193e-10
```

---------- FACIT-END ----------

Question XI.2 (24)

Under the null hypothesis of no change in distribution, what is the expected number of individuals placed in pretrial detention in the "Young" category if the total number of such placements in a specific year is 3000?

1 ☐ 978

2 ☐ 1364

3* ☐ 1566

4 ☐ 1960

5 ☐ 2048

---------- FACIT-BEGIN ----------

Under the null hypothesis the estimate of the proportion in the Young category is found by summing over all the years, which is then multiplied with the 3000 for that year:

```
print(tbl.sum().Young / tbl.sum().sum() * 3000)
```

```
1566.3204155013984
```

---------- FACIT-END ----------

Continue on page 32

Exercise XII

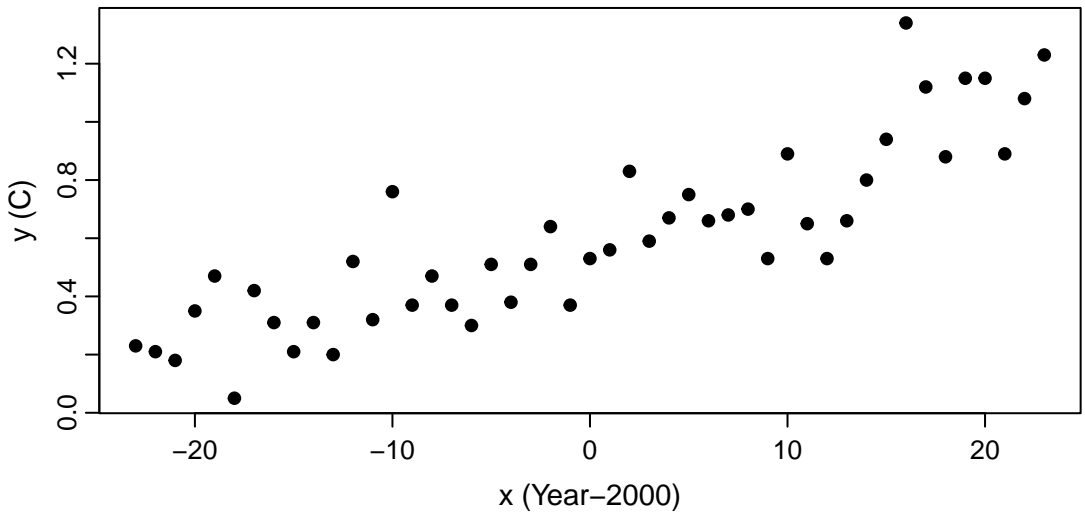

The figure below shows the average global temperature anomaly, which is the temperature minus average over the period 1900-2000 in [°C] as a function of time. The period is the years 1977 to 2023 (the x-axes is Year-2000).

As a first approach a simple linear regression model

$$Y_i = \beta_0 + \beta_1 x_i + \varepsilon_i$$

is fitted to the data. In the model Y_i is the temperature anomaly and x_i is the year (minus 2000), of observation i. The result is given below:

```
fit = smf.ols(formula = 'y ~ x', data = dat).fit()

print(fit.summary(slim=True))


                            OLS Regression Results
==============================================================================
Dep. Variable:                      y   R-squared:                       0.754
Model:                            OLS   Adj. R-squared:                  0.748
No. Observations:                  47   F-statistic:                     137.7
Covariance Type:            nonrobust   Prob (F-statistic):           2.76e-15
==============================================================================
                 coef    std err          t      P>|t|      [0.025      0.975]
------------------------------------------------------------------------------
Intercept      0.6015      0.023     26.639      0.000       0.556       0.647
x              0.0195      0.002     11.734      0.000       0.016       0.023
==============================================================================
```

```
print(round(np.sqrt(fit.scale),4))
```

```
0.1548
```

```
print(fit.pvalues)
```

```
Intercept    3.420248e-29
x            2.758270e-15
dtype: float64
```

Question XII.1 (25)

Which of the following statements about the assumptions of the model is not correct?

1 ☐ $\varepsilon_i \sim N(0, \sigma^2)$.

2 ☐ ε_i and ε_j are independent for $i \neq j$.

3 ☐ $V(\varepsilon_i) = V(\varepsilon_j)$ for all (i, j).

4* ☐ Y_i and ε_i are independent.

5 ☐ $Y_i \sim N(\beta_0 + \beta_1 x_i, \sigma^2)$.

---------- FACIT-BEGIN ----------

The assumption is $\varepsilon_i \sim N(0, \sigma^2)$ and i.i.d., hence Answer 1 is correct, Answer 2 is the first "i" in i.i.d, Answer 3 just state that the variance is the same for all i, hence also correct.

For answer 4 consider

$$Cov(Y_i, \varepsilon_i) = Cov(\beta_0 + \beta_1 x_i + \varepsilon_i, \varepsilon_i) = Cov(\varepsilon_i, \varepsilon_i) = V(\varepsilon_i) > 0 \tag{1}$$

hence Y_i and ε_i are not independent.

For Answer 5, note that if $\varepsilon_i \sim N(0, \sigma^2)$ then $\varepsilon_i + a \sim N(a, \sigma^2)$ and hence 5 is also true.

---------- FACIT-END ----------

Question XII.2 (26)

What is the conclusion (using significance level $\alpha = 0.05$) for the relationship between time (in years) and temperature based on the model (both conclusion and argument must be correct)?

1 ☐ The temperature changes significantly with time (`x`), since $0.0195 < 0.05$.

2 ☐ The temperature changes significantly with time (`x`), since $0.002 < 0.05$.

3 ☐ Time (`x`) have a significant effect on the temperature, since $0.002 < 0.05$.

4* ☐ The temperature changes significantly with time (`x`), since $2.758 \cdot 10^{-15} < 0.05$.

5 ☐ The temperature is a function of time (`x`), since $0.0195 < 0.05$.

---------- FACIT-BEGIN ----------

The answer where the p-value is compared to the significance level is the correct argument, and since it's lower the β_1 is significant different from zero, hence relationship is significant.

---------- FACIT-END ----------

Continue on page 35

Question XII.3 (27)

According to the model, in what year will the expected value of the temperature be 1 degree higher than the temperature in 2000 estimated by the model?

1* ☐ 2051

2 ☐ 2065

3 ☐ 2075

4 ☐ 2102

5 ☐ 2215

---------- FACIT-BEGIN ----------

y increase with $\hat{\beta} = 0.0195$ per year according to the model, hence

$$1 = \hat{\beta}_1 x_{1\text{degree}}$$
$$1/\hat{\beta}_1 = x_{1\text{degree}}$$

```
print(1/0.0195+2000)
```

```
2051.2820512820513
```

---------- FACIT-END ----------

Question XII.4 (28)

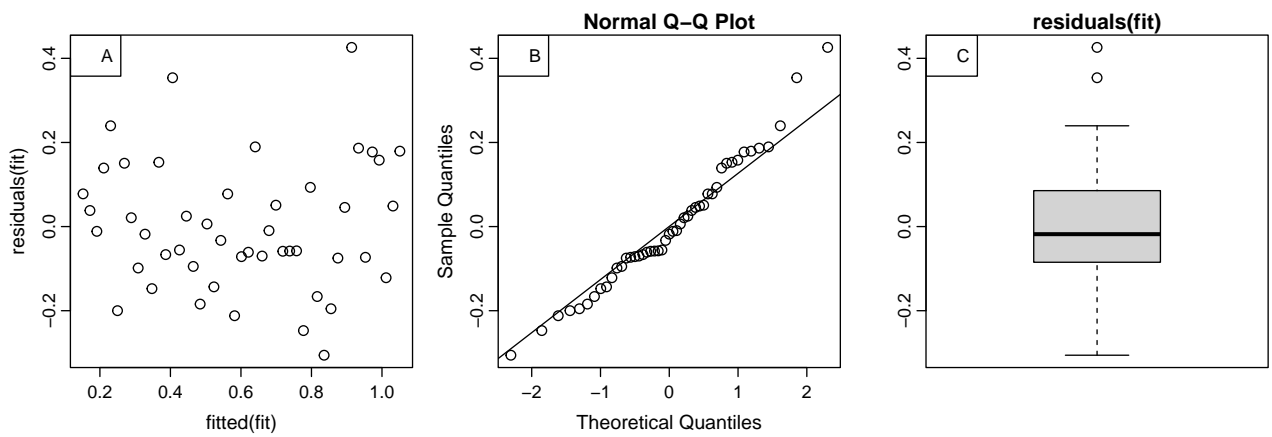

In order to validate the model the following residual plots have been created.

Based on the plots which of the following statements is correct (both the conclusion and the figure reference from which this can be concluded must be correct)?

1 ☐ The residuals seems to be independent, as seen on Plot B.

2 ☐ The residuals are clearly not identically distributed, as seen on Plot C.

3* ☐ There does not seem to be any systematic patterns in the residuals, as seen on Plot A.

4 ☐ There is clearly missing a quadratic term in the model, as seen on Plot C.

5 ☐ The variance homogeneity property is clearly violated, as seen on Plot B.

---------- FACIT-BEGIN ----------

Plot B cannot be used for assessing independence or variance homogeneity hence 1 and 5 are not correct. Plot C is a summary of all residuals hence it cannot be used for assessing if residuals are identically distributed or for systematic patterns, so 2 and 4 are not correct. Plot A can be used for identifying systematic patterns in the residuals, and there does not appear to be any, so answer 3 is correct.

---------- FACIT-END ----------

Question XII.5 (29)

Regardless of the conclusions in the previous questions, it is decided to fit a quadratic model

$$Y_i = \beta_0 + \beta_1 x_i + \beta_2 x_i^2 + \varepsilon_i, \quad \varepsilon_i \sim N(0, \sigma^2)$$

in the Python-code below `x2` represents x^2, further parts of the output from summary is removed, and some numbers are replaced by characters.

```
fit = smf.ols(formula = 'y ~ x + x2', data = dat).fit()
print(fit.summary(slim=True))

                            OLS Regression Results
==============================================================================
Dep. Variable:                      y   R-squared:                       0.779
Model:                            OLS   Adj. R-squared:                  0.769
No. Observations:                  47   F-statistic:                     77.49
Covariance Type:            nonrobust   Prob (F-statistic):           3.82e-15
==============================================================================
                 coef       std err       t      P>|t|      [0.025      0.975]
------------------------------------------------------------------------------
Intercept      0.5472833   0.0324647      A          D          -         -
x              0.0195317   0.0015949      B          E          -         -
x2             0.0002946   0.0001315      C          F          -         -
==============================================================================
```

In order to conclude if the quadratic term should be included in the model, which of the following conclusions is correct at a significance level $\alpha = 0.05$?

1 ☐ `C`=6.6 and $\hat{\beta}_2$ is significantly different from 0 as the critical value is 2.02.

2* ☐ `C`=2.2 and $\hat{\beta}_2$ is significantly different from 0 as the critical value is 2.02.

3 ☐ `B`=11.7 and $\hat{\beta}_1$ is significantly different from 0 as the critical value is 1.96.

4 ☐ `A`=26.6 and $\hat{\beta}_1$ is significantly different from 0 as the critical value is 1.96.

5 ☐ `C`=2.2 and $\hat{\beta}_2$ is <u>not</u> significantly different from 0 as the critical value is 2.02.

---------- FACIT-BEGIN ----------

It appear that we will need the test statistics

```
print("A=", 0.5472833/0.0324647)

A= 16.85779631415045

print("B=", 0.0195317/0.0015949)

B= 12.246347733400212

print("C=", 0.0002946/0.0001315)

C= 2.240304182509506
```

hence only answer 2 and 5 could be correct. `C` should be compared to the critical value

and since `C` is greater than the critical value then $\hat{\beta}_2$ is significantly different from 0 (answer 2).

---------- FACIT-END ----------

Continue on page 38

Exercise XIII

10 individuals recorded their systolic blood pressure levels in the morning on January 1 and July 1. From these measurements, we aim to explore whether there's a significant difference in systolic blood pressure between winter and summer. It can be assumed that the systolic blood pressure measurements in winter and summer follow a normal distribution.

Question XIII.1 (30)

Which is the most appropriate analysis?

1 ☐ Test of difference between two proportions

2 ☐ t-test using a pooled variance

3 ☐ Welch t-test

4* ☐ Paired t-test

5 ☐ Test using a binomial distribution

---------- FACIT-BEGIN ----------

Since it's the same 10 individuals on which the measurements are done, then the two samples must be paired.

---------- FACIT-END ----------

The exam is finished. Enjoy the vacation!